The Rainforest: Geography

Worksheet 1A

Name: _____ **Date:** _____

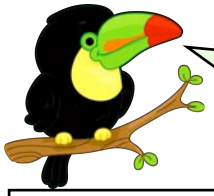

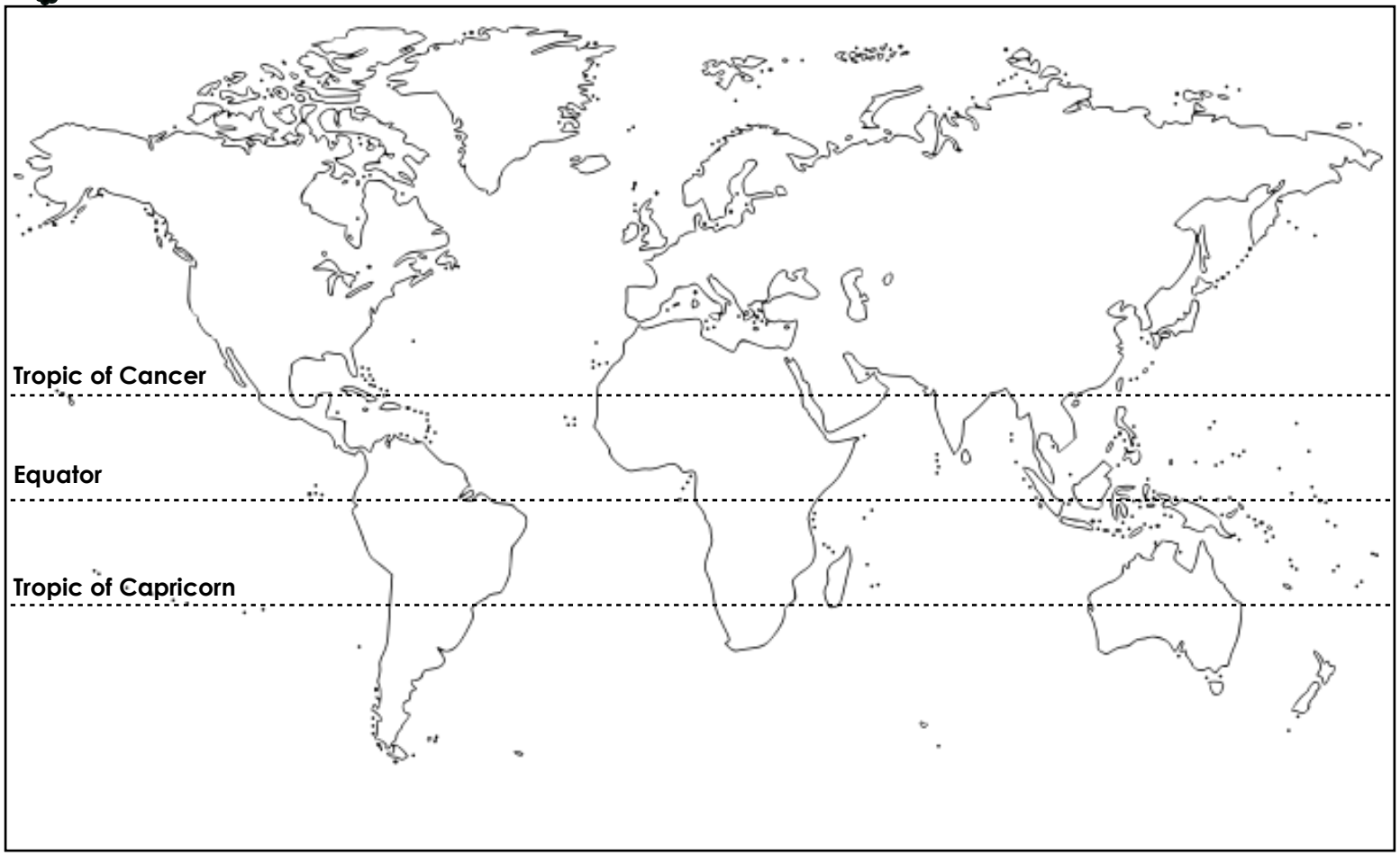

Rainforests are found between the tropic of Cancer and the tropic of Capricorn. Can you shade this area in on the map?

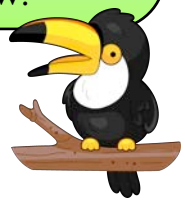

Now see if you can find 3 different countries that have areas of rainforest in them and write them below.

Copyright © PlanBee Resources Ltd 2013

The Rainforest: Geography

Worksheet 1B

Name: _____ **Date:** _____

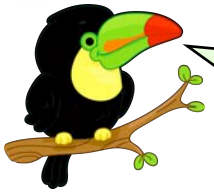

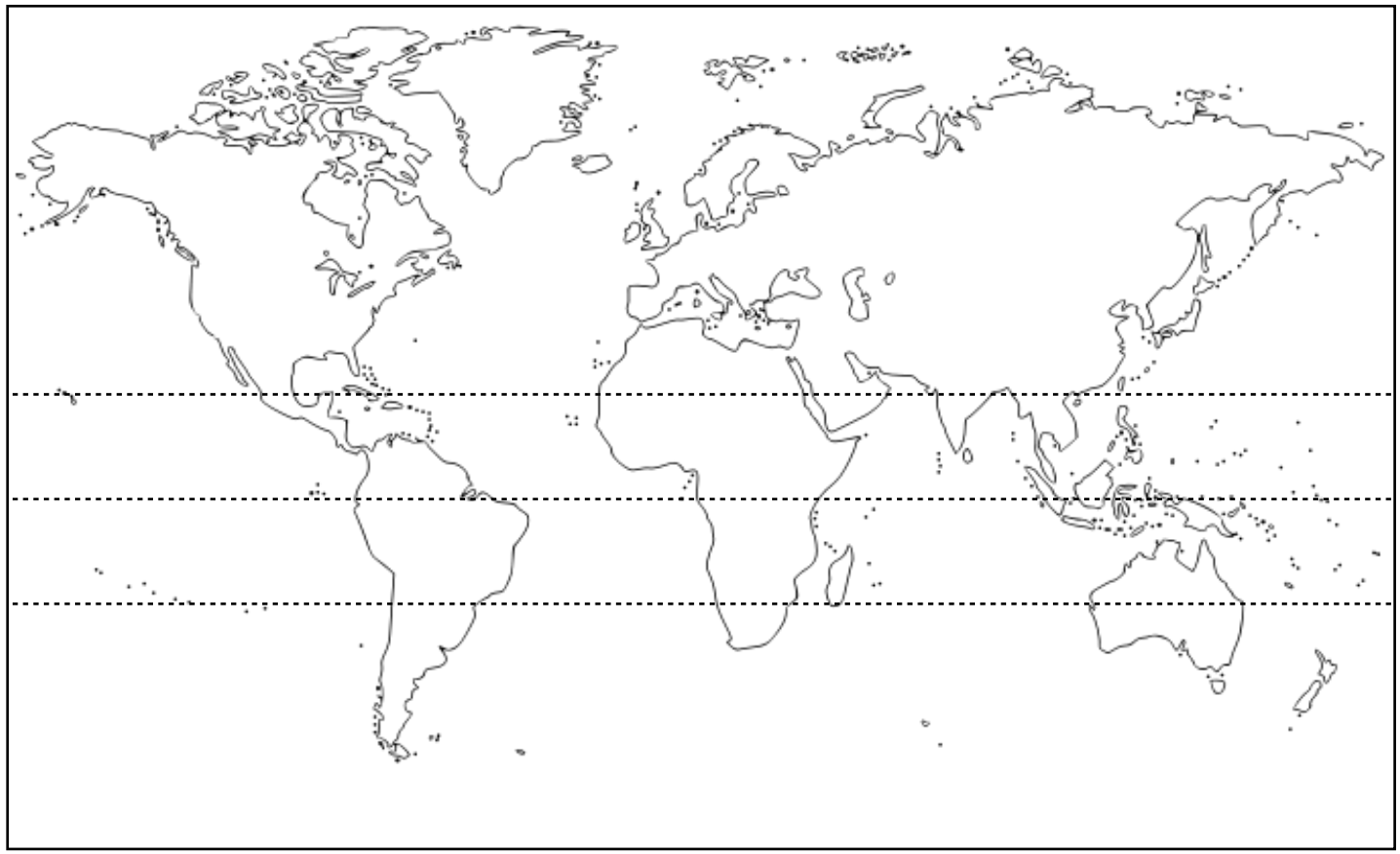

Can you use the words below to label the map and then shade the area where the world's rainforests are?

Equator	Tropic of Cancer	Tropic of Capricorn

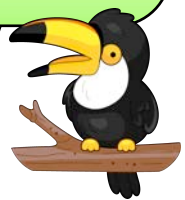

Now see if you can find 6 different countries that have areas of rainforest in them and write them below.

Copyright © PlanBee Resources Ltd 2013

Name: _____ Date: _____

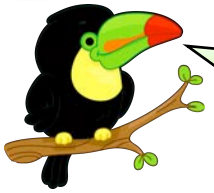

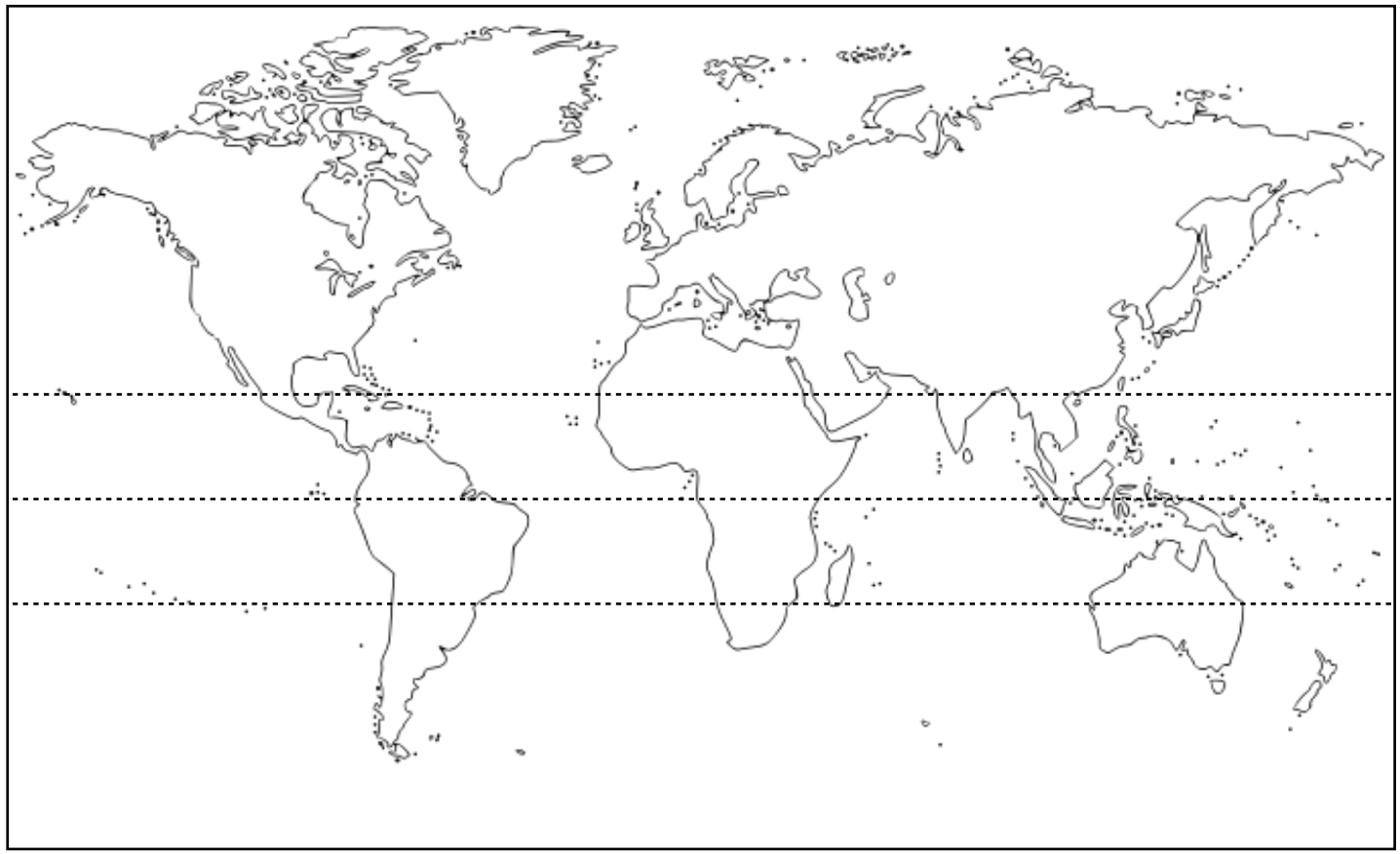

Can you use the words below to label the map and then shade the area where the world's rainforests are?

Equator	Tropic of Cancer	Tropic of Capricorn

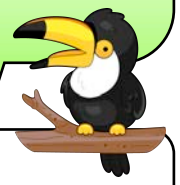

Now find as many countries as you can that have areas of rainforest in the and list them in the box.

Copyright © PlanBee Resources Ltd 2013

Name: _____ Date: _____

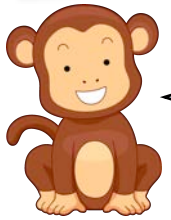

Can you use the Rainforests Map and the World Map to find out which countries have rainforests and which don't?

These countries have areas of rainforest	These countries do not have areas of rainforest

Copyright © PlanBee Resources Ltd 2013

Name: _____ Date: _____

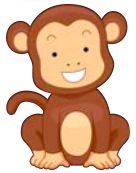

Can you use the Rainforests Map and the World Map to find out which countries have rainforests and which don't? Fill in the chart below and see if you can find out which continent each country is in too!

These countries have areas of rainforest		These countries do not have areas of rainforest	
Country	Continent	Country	Continent

Copyright © PlanBee Resources Ltd 2013

The Rainforest: Geography

World Map

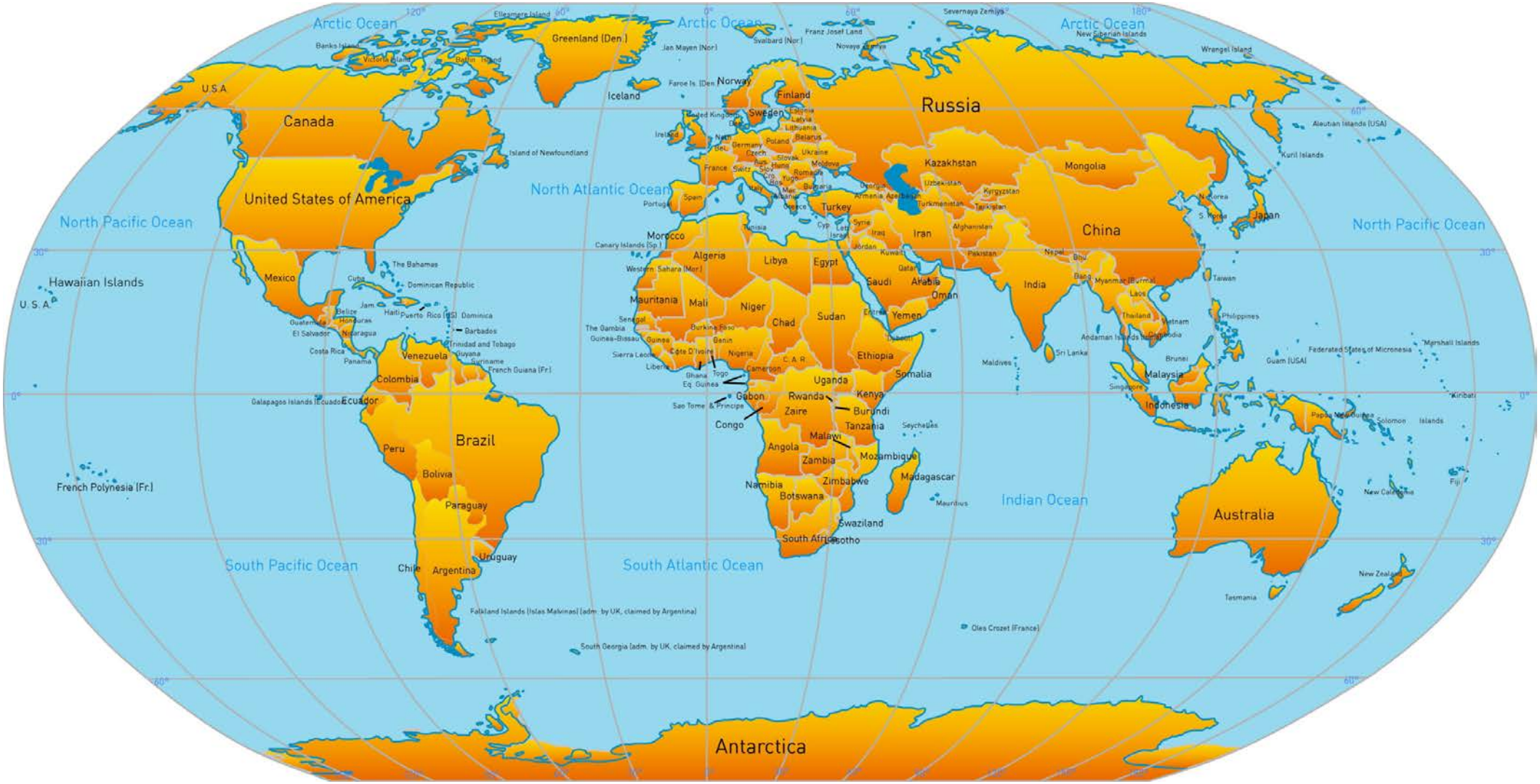

Copyright © PlanBee Resources Ltd 2013

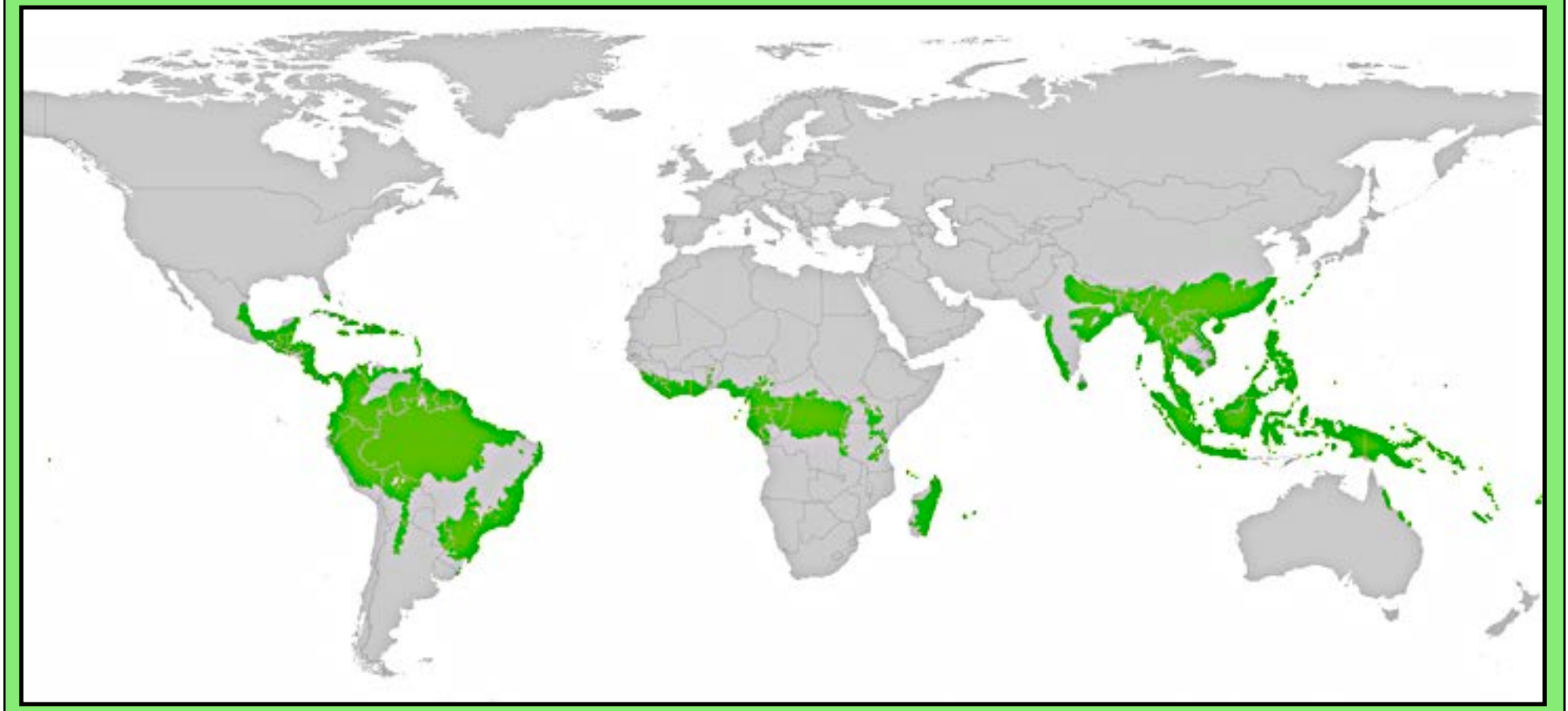

A map showing the location of tropical rainforests

Copyright © PlanBee Resources Ltd 2013

Brazil	Canada	Venezuela	Malaysia	Congo
United Kingdom	Algeria	Russia	Ecuador	Egypt
Norway	Columbia	Nigeria	India	Uruguay
China	Bolivia	Mexico	Zaire	Turkey
Côte d'Ivoire	Indonesia	Peru	Papua New Guinea	Madagascar

Copyright © PlanBee Resources Ltd 2013